ACTIVITY 1

Complete the table below

	SOLIDS	LIQUIDS	GAS
Diagram	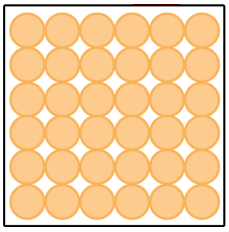	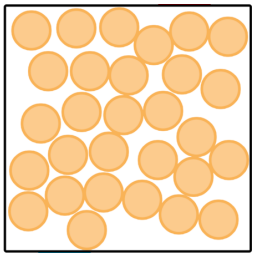	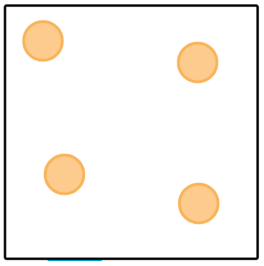
Shape & volume			
Arrangement of particles			
Distance (spaces) between particles			
The movement of the particles			
The forces between particles			