Grade 9 - Mathematics

Functions and Relations 3

Activity

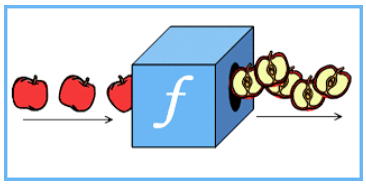

Look at each diagram and

a) fill in the table according to the numbers of shapes in relation to the number of circles
b) work out the formula
c) find the values of the number of circles for 10 shapes
d) find the number of shapes for 60 circles

1. 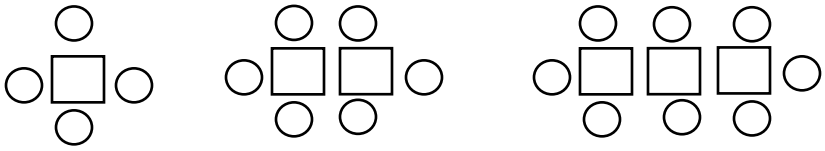

2.

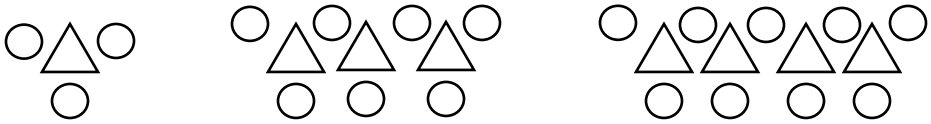

3.

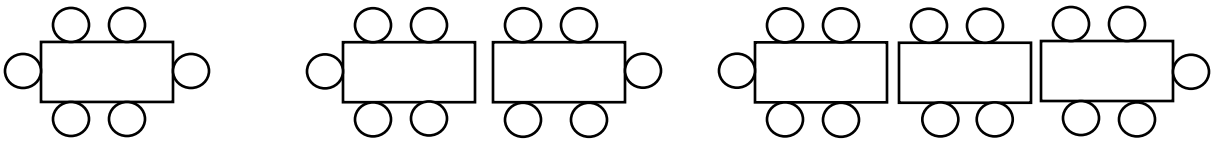