WorksheetCloud

Grade 9 - Mathematics

Surface Area and Volume 3

Activity

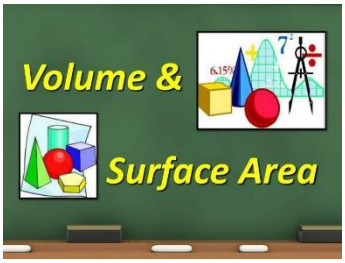

Work out the surface area and volume of cylinder

1.

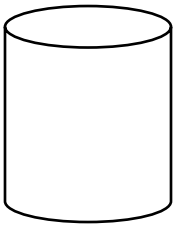

r = 3m

h = 5m

grade8@worksheetcloud.com

2.

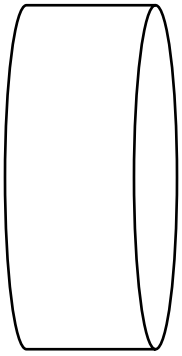

r = 14cm

h = 6cm

3.

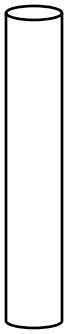

r = 0,5mm

h = 12mm

4.

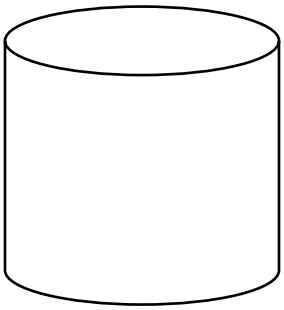

Circumference = 45cm

h = 60cm