WorksheetCloud: Memorandum

Graad 2

Wiskunde

Tiene en ene

Verdubbel die kolle	verdubbel(skryf die som)
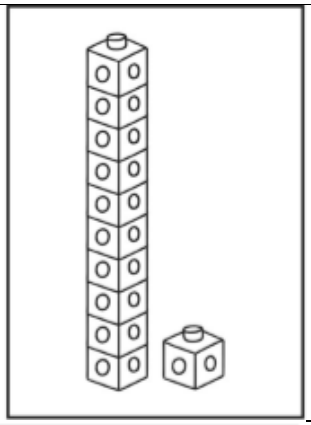	10+1 =12
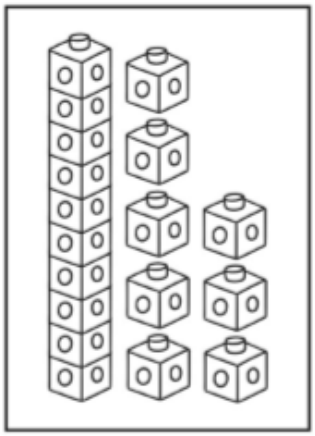	10 + 8 = 18
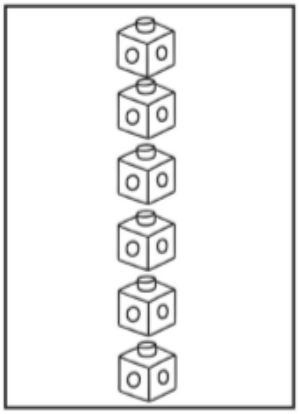	6

Hoeveel tiene en hoeveel ene?

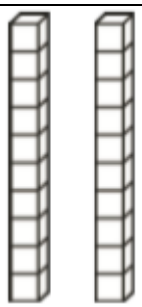	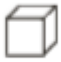
2	1
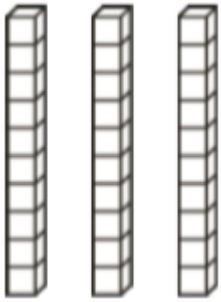	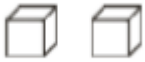
3	2
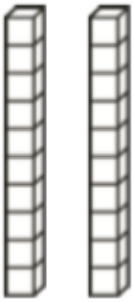	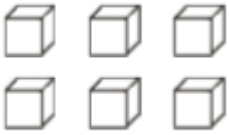
2	6

Maak jou eie getal deur die blokkies te teken! Besluit hoeveel tiene en hoeveel ene daar in jou getal is.

Enige getal bv 22. 2 torings van 10 en 2 ene