WorksheetCloud: WORKSHEET

Grade 2 Maths

Elapsed Time

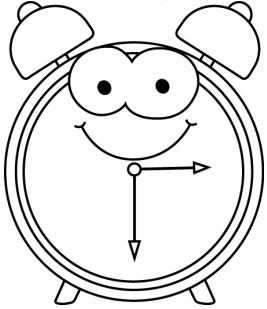

Ben has an afternoon nap. Write the start time and the end time on the lines below the clocks:

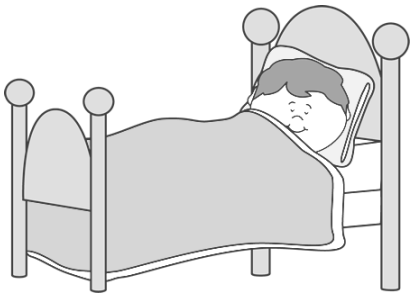	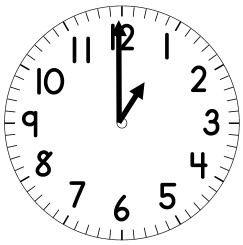	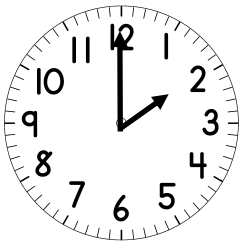
	__ o'clock	__ o'clock
How much time has passed? _____		

Emma goes to a birthday party. When does it start and end?

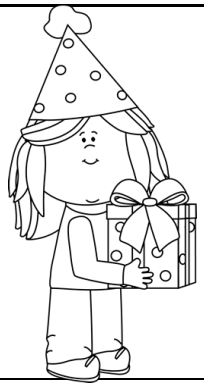	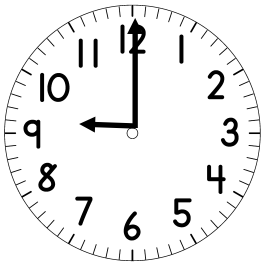	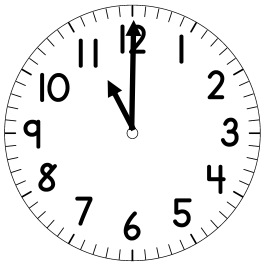
	__ o'clock	__ o'clock
How much time has passed? _____		

Brett has swimming lessons. When does it start and end?

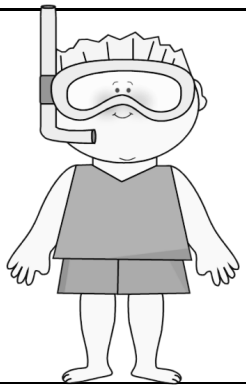	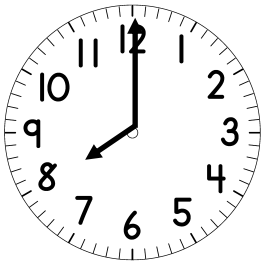	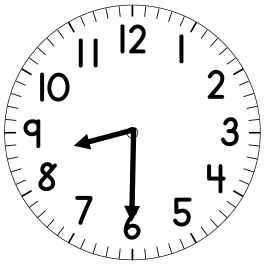
	__ o'clock	half past __
How much time has passed? _____		